Student Run Chart for _____

Number Correct

6																												
5																												
4																												
3																												
2																												
1																												
0	1	2	3	4	5	6	7	8	9	10	11	12	13	14	15	16	17	18	19	20	21	22	23	24	25	26	27	28

Quiz Number

©From LtoJ Consulting Group, Inc.

Scatter Diagram

Number Correct

6																												
5																												
4																												
3																												
2																												
1																												
0																												
	1	2	3	4	5	6	7	8	9	10	11	12	13	14	15	16	17	18	19	20	21	22	23	24	25	26	27	28

Quiz Number

©From LtoJ Consulting Group, Inc.

Class Run Chart

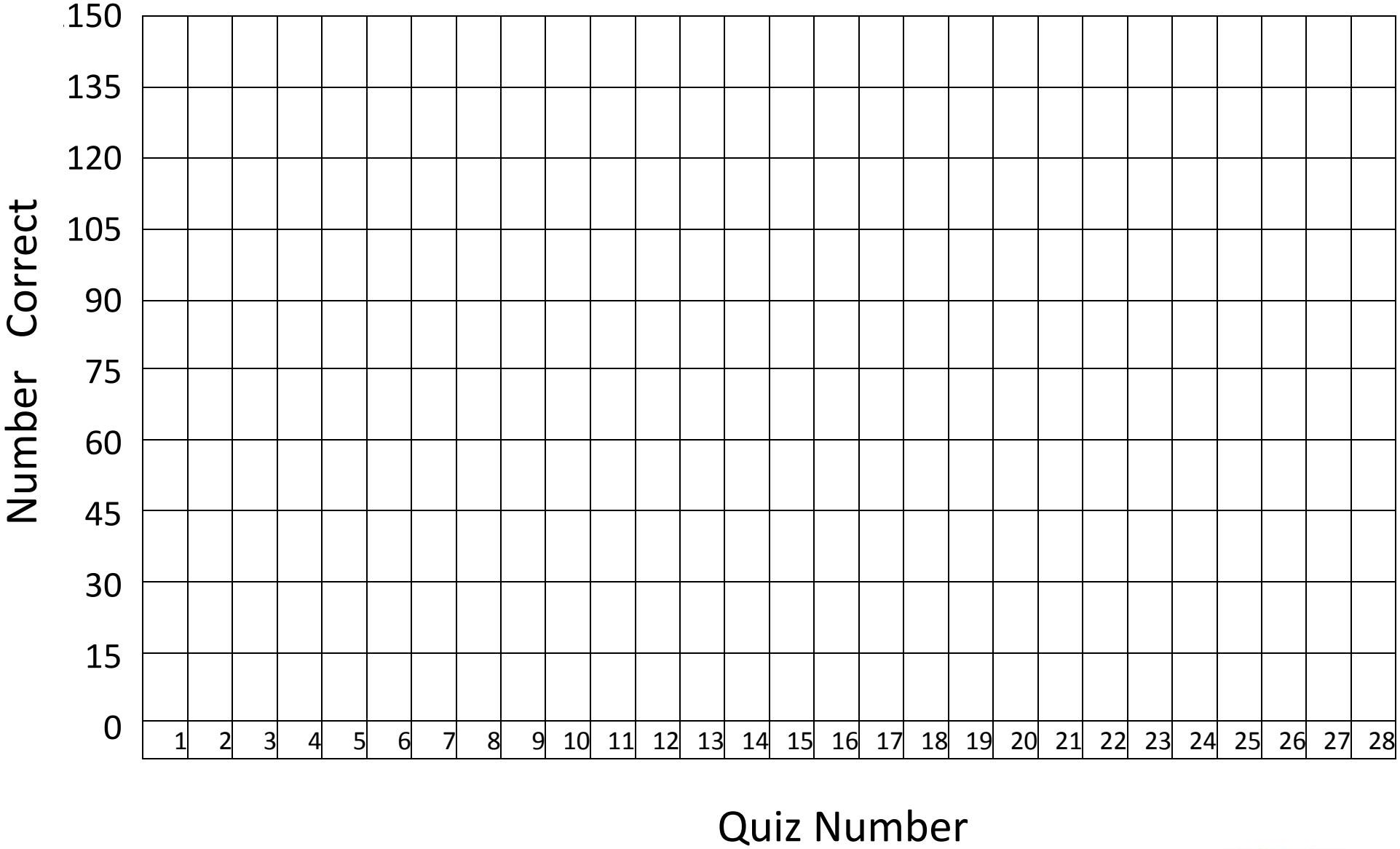

©From LtoJ Consulting Group, Inc.

Histogram for Quiz # _____

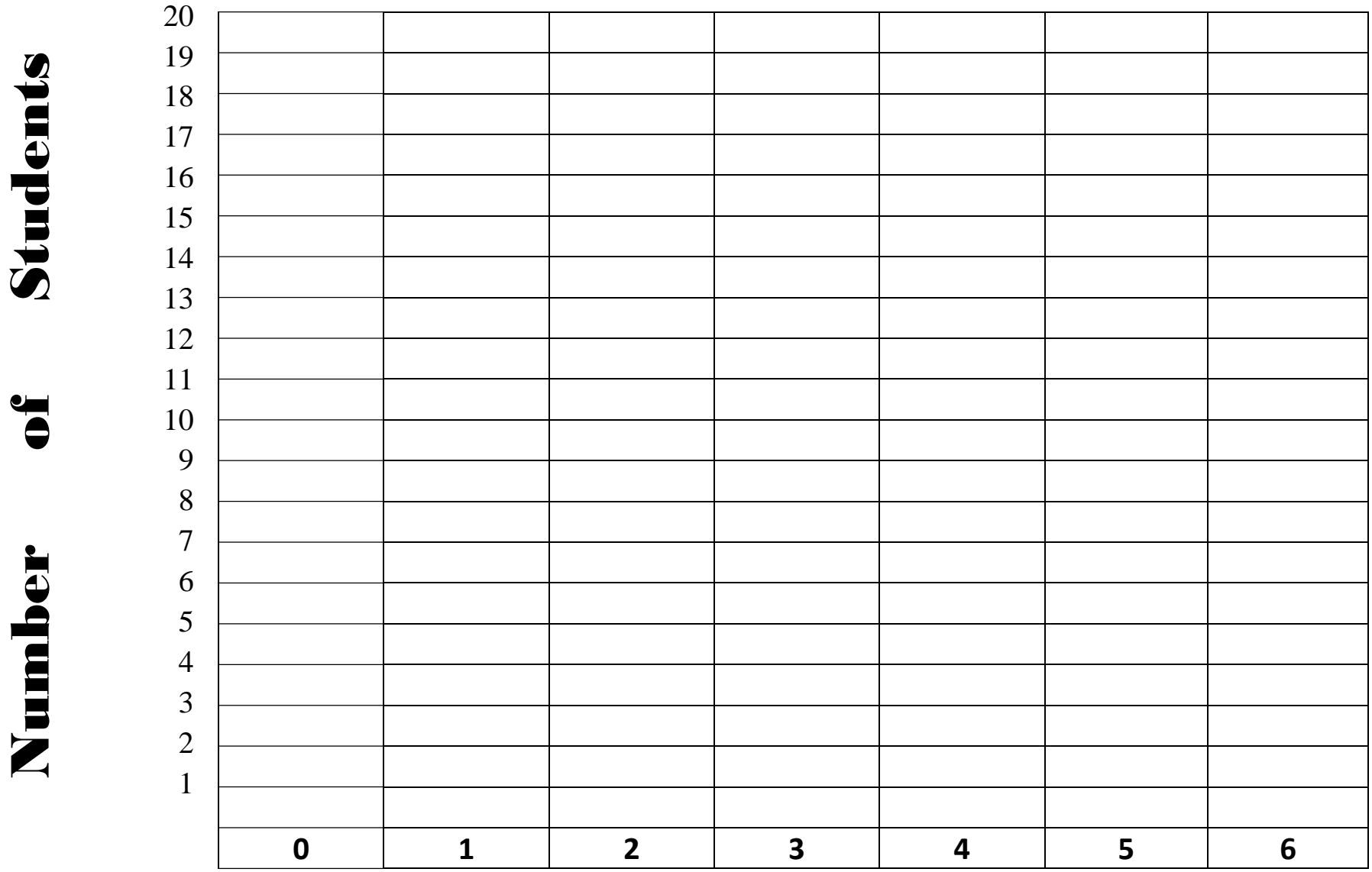

©From LtoJ Consulting Group, Inc.

Errors for Quiz # _____

Number of Errors

24						
23						
22						
21						
20						
19						
18						
17						
16						
15						
14						
13						
12						
11						
10						
9						
8						
7						
6						
5						
4						
3						
2						
1						
Most to Fewest Missed						

Six Errors in Rank Order

© From LtoJ Consulting Group, Inc.